Chegg Study Textbook Solutions Expert Q&A Practice NEW! Search

Question: Sketch the asymptotes of the Bode plot magnitude and phase ...

(3 bookmarks)

Sketch the asymptotes of the Bode plot magnitude and phase for each of the following open-loop transfer functions. After completing the hand sketches, verify your result using Matlab. Turn in your hand sketches and the Matlab results on the same scales.

(a) $L(s) = \frac{2000}{s(s+200)}$

(b) $L(s) = \frac{100}{s(0.1s+1)(0.5s+1)}$

(c) $L(s) = \frac{1}{s(s+1)(0.02s+1)}$

(d) $L(s) = \frac{1}{(s+1)^2(s+10)^2}$

(e) $L(s) = \frac{10(s+4)}{s(s+1)(s+100)}$

(f) $L(s) = \frac{1000(s+0.1)}{s(s+1)(s+8)^2}$

(g) $L(s) = \frac{(s+5)(s+10)}{s(s+1)(s+100)}$

(h) $L(s) = \frac{4s(s+10)}{(s+100)(s+500)}$

(i) $L(s) = \frac{s}{(s+1)(s+10)(s+50)}$

Show transcribed image text

Expert Answer

kotamsettijhansi answered this
5,962 answers

Was this answer helpful? 0 1

a) $L(s) = \frac{200}{s(s+200)}$ => time constant form ak. $= \frac{200}{200s(1+\frac{s}{200})}$

$L(s) = \frac{1}{s(1+\frac{s}{200})}$; corner frequency = 200 rad/sec

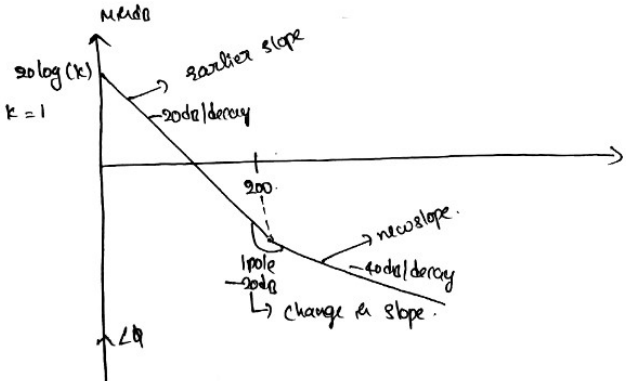

Bode plot-

For finite poles -> slope -> -20db/decay -> -90°

For finite zeros -> slope -> +20db/decay -> +90°

if pole at origin. take initial slope as +20db/decay but actual value is -20db/decay.

if zero at origin take initial slope as -20db/decay but actual value is +20 db/decay

Change in slope = new slope - earlier slope.

Post a question
Answers from our experts for your tough homework questions
Enter question
Continue to post
19 questions remaining

My Textbook Solutions
Feedback Control
Feedback... 8th Edition
Introductio... 3rd Edition
Fundament... 7th Edition
View all solutions

Electrical Engineering Chegg tutors who can help right now
Salmaan F. National Institute of ... 256
Sohaib Q. National Institute of ... 279
Mohamed M. Zewail City for Scien... 9
Find me a tutor

Chegg Study Textbook Solutions Expert Q&A Practice NEW!

Become a Tutor
Chegg For Good
College Marketing
Corporate Development
Investor Relations
Jobs
Join Our Affiliate Program
Media Center
Site Map

Advertising Choices
Cookie Notice
General Policies
Intellectual Property Rights
International Privacy Policy
Terms of Use
Chegg Tutors Terms of Service
US Privacy Policy
Your CA Privacy Rights
Honor Code

Cheap Textbooks
Chegg Coupon
Chegg Play
Chegg Study Help
College Textbooks
eTextbooks
Chegg Math Solver
Mobile Apps

Online Tutoring
Sell Textbooks
Solutions Manual
Study 101
Test Prep
Textbook Rental
Used Textbooks
Digital Access Codes

Easybib
Internships.com
Studyblue

Customer Service
Give Us Feedback
Help with Chegg Tutors
Help with eTextbooks
Help to use EasyBib Plus
Manage Chegg Study Subscription
Return Your Books
Textbook Return Policy

PayPal VERIFIED
BBB
OVER 6 MILLION TREES PLANTED

© 2003-2019 Chegg Inc. All rights reserved.